Name: _____ Primary 5-a-day Bronze

13th January

$9 + 29 = 2 \times \square$

50×7

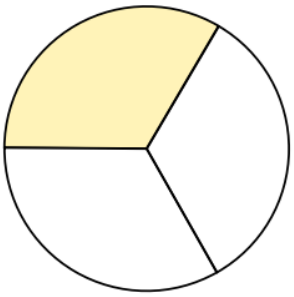

What fraction of this shape is shaded?

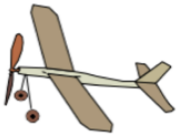

A toy costs £5

A shop makes £45 from selling the toy

How many toys were sold?

Lucy leaves her house at 2pm.

It takes her 15 minutes to walk to her friend's house.

She plays football for 20 minutes.

Lucy then walks home.

What time does Lucy get back home?

© Corbettmaths 2017