Name: _____ Primary 5-a-day Bronze

6th January

$46 \div 2$

4×8

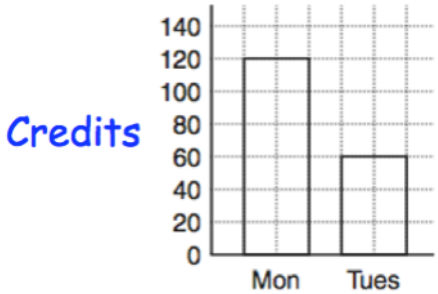

The bar chart shows how many credits Year 6 were given on Monday and Tuesday

How many credits did Year 6 get on Monday?

How many more credits did Year 6 get on Monday than Tuesday?

Menu

Burger	90p
Egg	70p
Chips	80p
Mash	65p
Drink	55p

Aaron buys a portion of chips and a drink.

How much does that cost?

© Corbettmaths 2017