Name: _____ Primary 5-a-day Gold

23rd February

$$\begin{array}{r} 68494 \\ +\ 22285 \\ \hline \end{array}$$

10% of 40

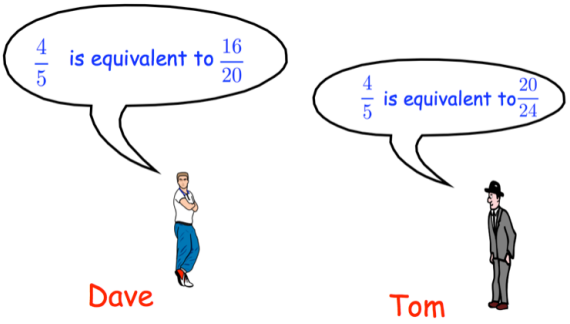

Is either man correct?

4,500 metres = ☐ kilometres

9,000 centimetres = ☐ metres

800 grams = ☐ kilograms

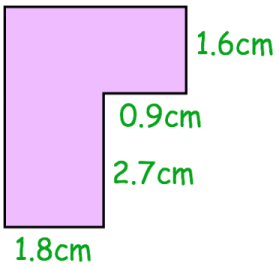

Find the perimeter of this shape

© Corbettmaths 2017