Name: _____ Primary 5-a-day Gold

31st January

$9 \overline{)567}$

$200 - 210$

A basketball team plays 5 matches
The number of points they score in each match is

58, 41, 57, 39, 55

Work out the mean number of points scored

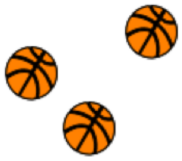

Reflect the shape in the red mirror line

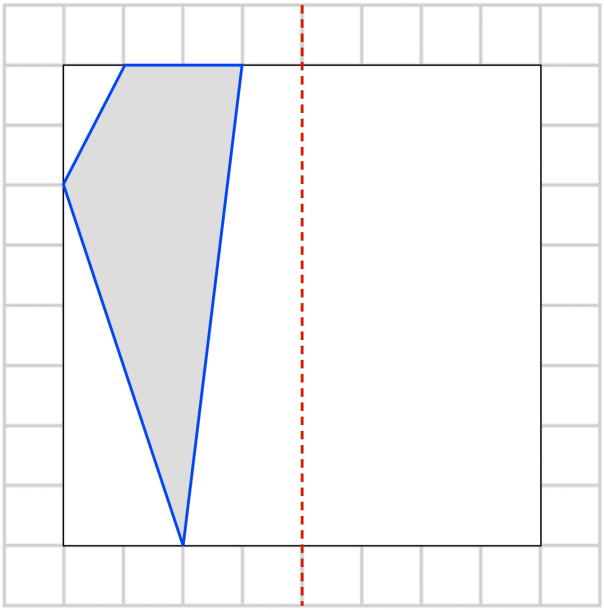

Translate triangle B 6 squares **right** and 1 square **up**

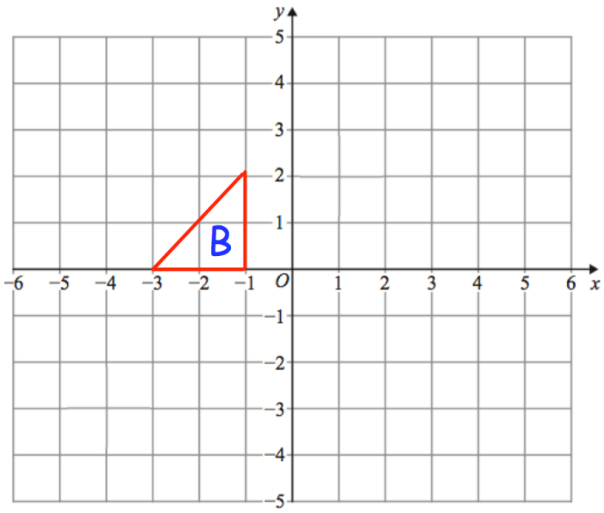

© Corbettmaths 2017