Name: _____ Primary 5-a-day Gold

5th January

$1{,}073 \times 7$

2^3

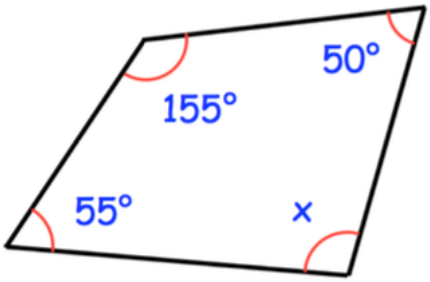

Find the size of the missing angle

Here is part of a timetable for a bus

Southville	09 18	10 38	12 05
Leek	09 28	10 48	-------
Milton	09 41	11 01	-------
Newtown	09 49	11 09	-------
Red Island	09 55	11 15	12 36
Sandville	10 13	11 33	-------
Bakerstown	10 31	11 51	13 00

A bus leaves Southville at 10:38

How long does the journey to Newtown take?

Anthony arrives at the Milton bus stop at 09:29
He waits for the next bus to Red Island

How many minutes should he wait?

At what time should Anthony arrive at Red Island?

© Corbettmaths 2017