Name: _____ Primary 5-a-day Silver

14th February

$$\frac{3}{10} + \frac{3}{10} + \frac{3}{10}$$

$$543 \times 3$$

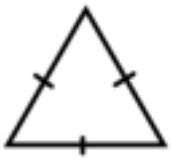

What type of triangle is shown?

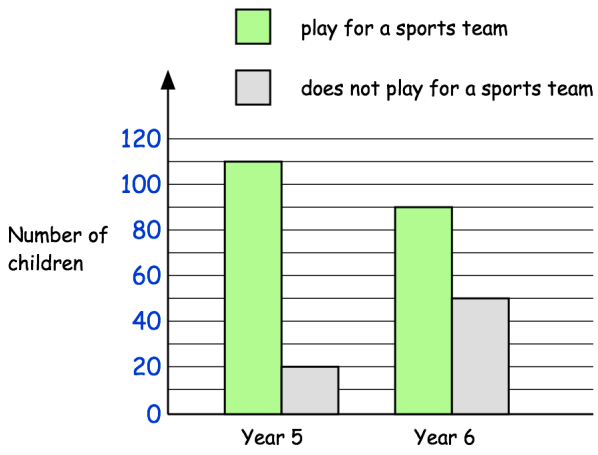

How many more children in Year 5 play for a sports team than children that do not?

How many more students are in Year 6 than Year 5?

© Corbettmaths 2017