Name: _____ Primary 5-a-day Silver

28th February

$4.9 + 2.2$

$5{,}000 \div 10$

Match each measurement to the type of angle.

180°	Reflex angle
79°	Acute angle
90°	Straight line
198°	Right angle
94°	Obtuse angle

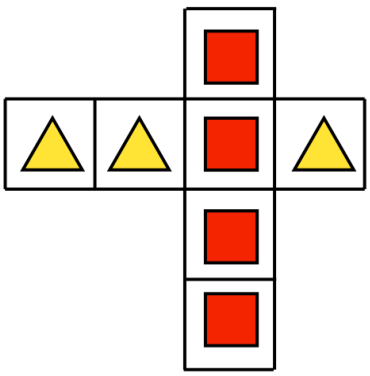

Total of 100

Total of 79

Each shape stands for a number

Work out the value of each shape

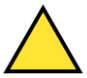 = _____

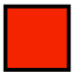 = _____

© Corbettmaths 2017