Name: _____ Primary 5-a-day Silver

27th January

$5 - 7$

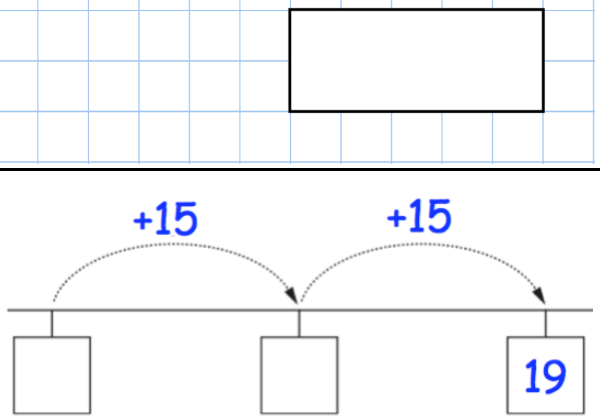

$\frac{3}{5}$ *of* 35

Find the missing numbers

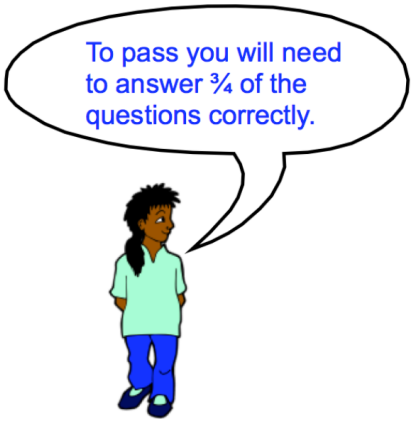

Mrs Johnson set 6 students a test.
The test has 20 questions

The results were:

Alan	14
Barry	16
Carl	13
Donna	19
Emma	20
Fiona	10

Which students passed the test?

© Corbettmaths 2017