Name: _____ Primary 5-a-day Bronze

12th August

$55 + 160$

$5 \times 10 \times 3$

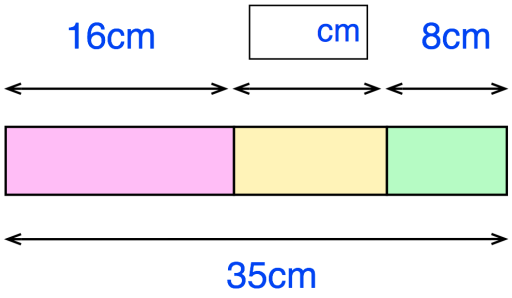

A red block, yellow block and green block are placed in a row.

Find the length of the yellow block

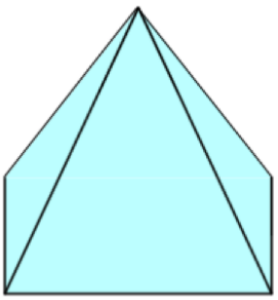

How many vertices does a square based pyramid have?

Find the two missing numbers

$$\begin{array}{r} 9\,\square \\ -\ \square\,5 \\ \hline 2\,7 \end{array}$$

© Corbettmaths 2017