Name: _____ Primary 5-a-day Bronze

25th July

$34 + 81$

$500 - 43$

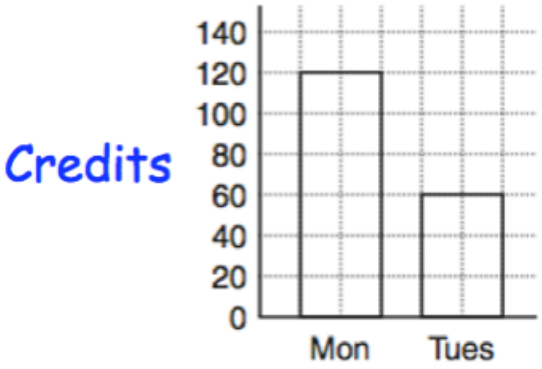

The bar chart shows how many credits Year 6 were given on Monday and Tuesday

How many credits did Year 6 get on Tuesday?

How many credits did Year 6 get in **total** on Monday and Tuesday?

43	14	40	56	33
19	46	28	20	17

What is the biggest number you can get by **adding** any two numbers from the grid?

© Corbettmaths 2017