Name: _____ Primary 5-a-day Bronze

7th June

$\frac{1}{2}$ of 50

$638 + 100$

Write the number **529** in words

Write the number **three hundred and twelve** in figures

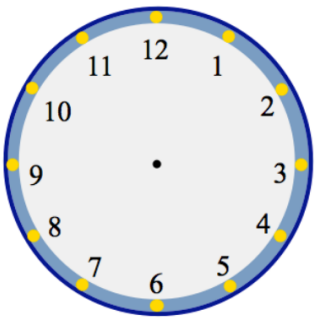

Show the time **quarter to one** on the clock

George puts these five numbers in their correct place on a number line.

409 397 411 395 408

Write the number **closest** to 400

© Corbettmaths 2017