Name: _____ Primary 5-a-day Bronze

13th March

50×4

$2 \overline{)5\ 6}$

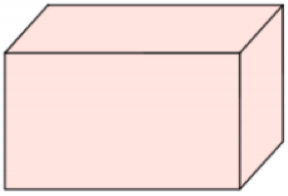

How many edges does a cuboid have?

Vinnie has **four** coins

He has 90p

Write what the four coins could be

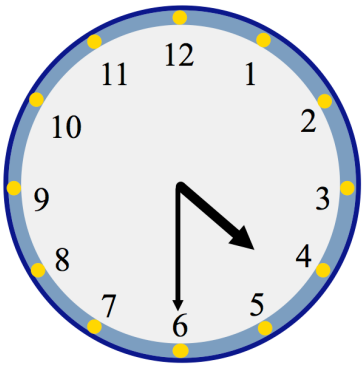

What time is shown on the clock?

© Corbettmaths 2017