Name: _____ Primary 5-a-day Bronze

14th May

$18 \div 3$

$$\begin{array}{r} 2\ 2 \\ \times\quad 3 \\ \hline \end{array}$$

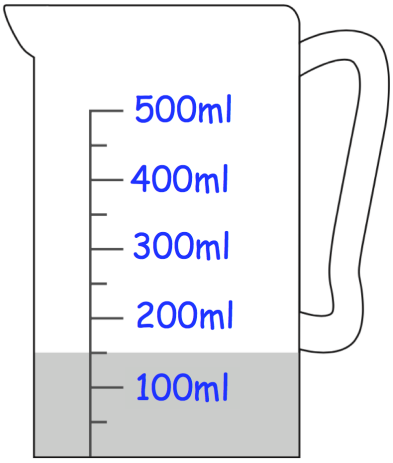

Ronan has a jug with some water in.

How much water is in the jug?

How many more millilitres must he add to have 400 millilitres?

Draw a pentagon

© Corbettmaths 2017