Name: _____ Primary 5-a-day Gold

8th April

10% of 700

$$\frac{9}{10} - \frac{2}{5}$$

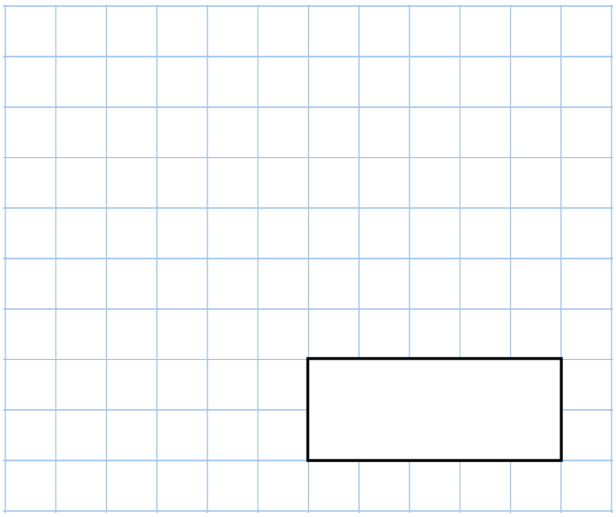

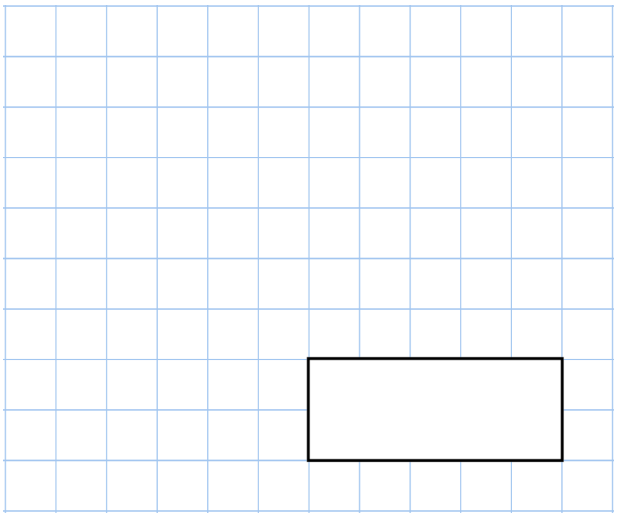

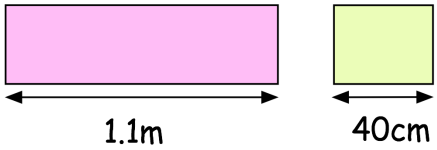

Toby makes a pattern with the rectangles above

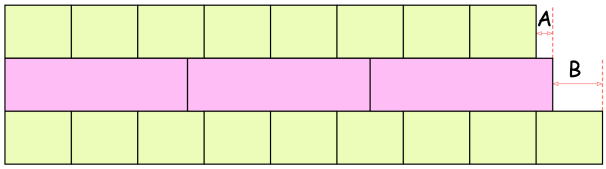

Calculate the length of A

Calculate the length of B

Chloe has completed her homework.

What has Chloe done wrong?

(a) $\frac{3}{4} = \frac{\boxed{4}}{16}$

(b) $\frac{\boxed{3}}{5} = \frac{6}{15}$

© Corbettmaths 2017