Name: _____ Primary 5-a-day Gold

16th August

Simplify $\frac{24}{30}$

$132 \div 12$

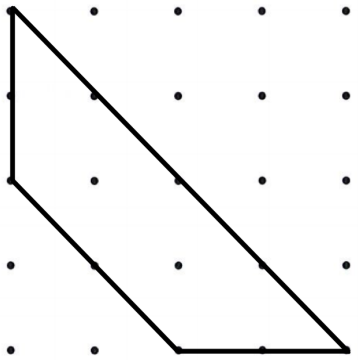

Paul draws this shape on a grid

He turns his grid one quarter turn anticlockwise

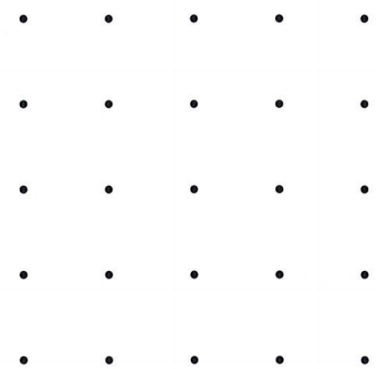

Draw the shape in its new position after the turn

Clara runs 1.3 kilometres every day.
Work out how far Clara runs in one week

Give your answer in metres

© Corbettmaths 2017