Name: _____ Primary 5-a-day Gold

6th August

14^2

$\frac{7}{15} - \frac{1}{5}$

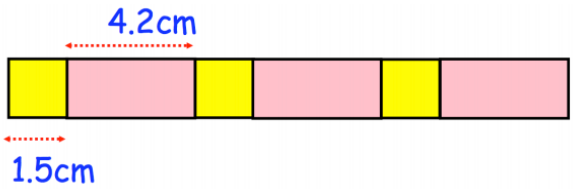

Shown is a shape made from three identical squares and three identical rectangles.

Calculate the perimeter

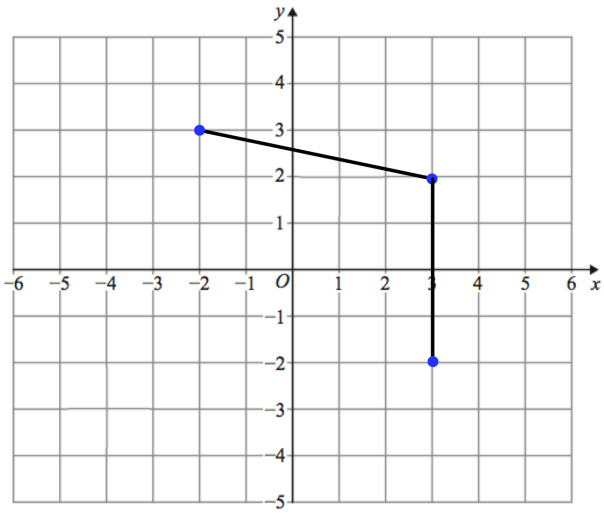

Two sides of a parallelogram have been drawn.

Complete the parallelogram

How many lines of symmetry does the parallelogram have?

© Corbettmaths 2017