Name: _____ Primary 5-a-day Gold

18th July

$0.08 \times 1{,}000$

$60\overline{)1440}$

Round 371,527 to the nearest 10,000

Round 371,527 to the nearest 1,000

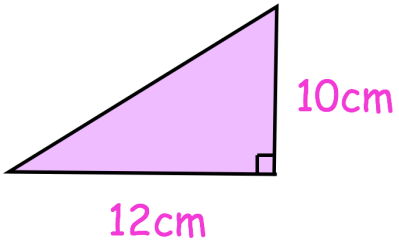

Find the area of this triangle

3,100 people watched a match between Rovers and City.

10% of the fans are children

How many fans are adults?

© Corbettmaths 2017