Name: _____ Primary 5-a-day Gold

11th June

$$0.6 = \frac{\square}{\square}$$

$$1{,}040 \div 40$$

There are 1,596 fans at a football match.

$\frac{3}{7}$ of the fans are children.

How many adults attended the football match?

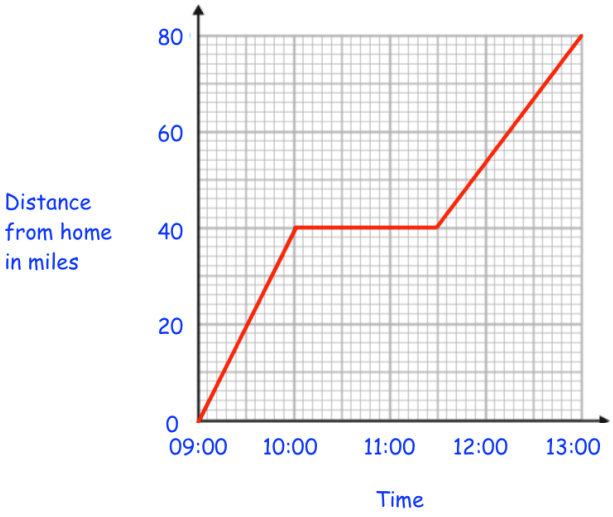

Natalie travels from her home to London. She stopped and visited her friend Edward on the way.

How far was Natalie from home when she visited Edward?

How long did Natalie stop for?

© Corbettmaths 2017