8th March

$$5{,}030{,}124 - 3{,}111{,}809$$

$$\begin{array}{r} 3\ 7\ 9\ 1 \\ \times \quad 3\ 1 \\ \hline \end{array}$$

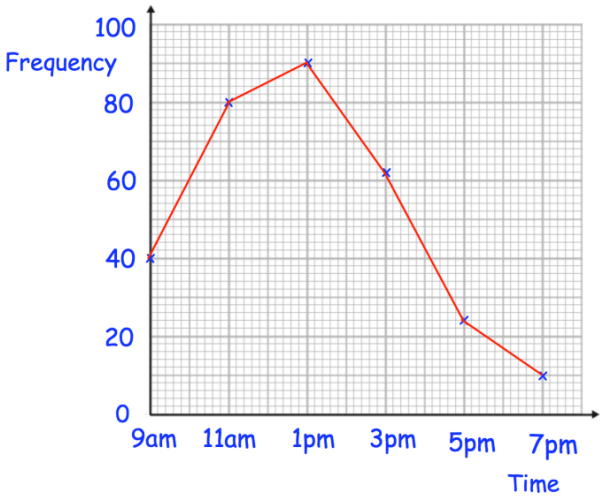

Sally recorded the number of cars in a car park at 9am, 11am, 3pm, 5pm and 7pm.

The line graph shows her results

Estimate the number of cars in the car park at 10am.

Estimate the number of cars in the car park at midnight

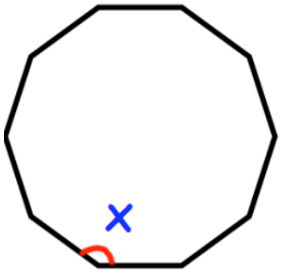

Shown is a regular decagon

Find the size of angle x

© Corbettmaths 2017