Name: _____ Primary 5-a-day Platinum

4th May

$2520 \div 105$

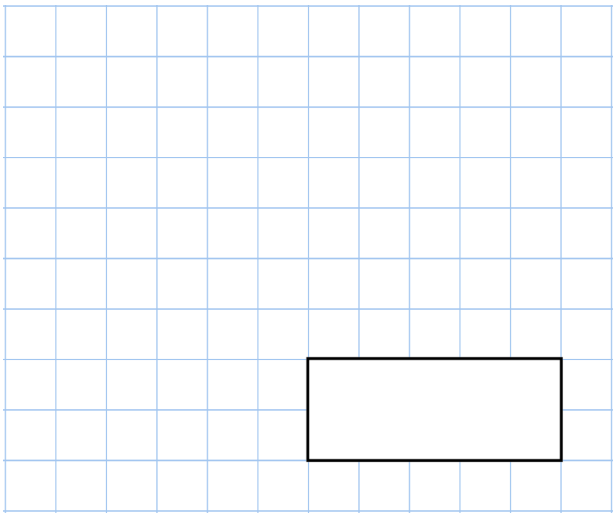

1.02×68

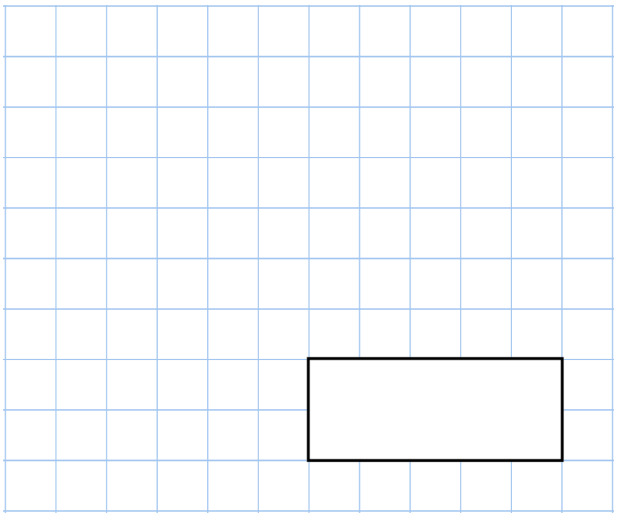

Here are two similar shapes

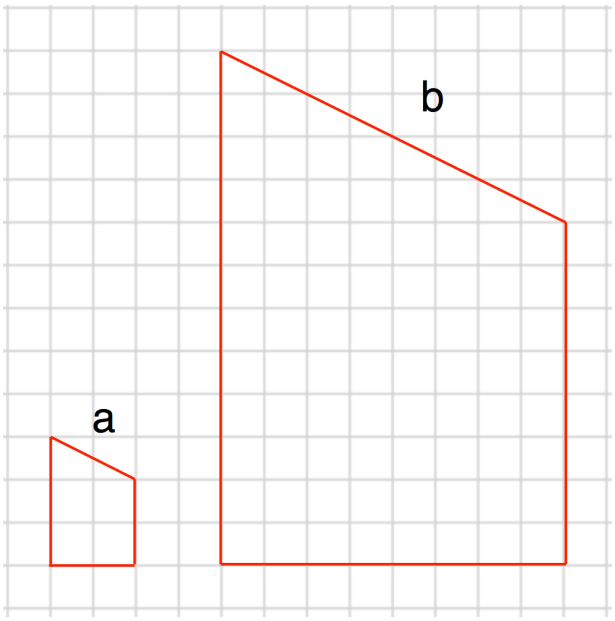

Write the ratio of side a to side b

Find the area of the largest shape

Rory spends $\frac{2}{5}$ of his pocket money on a cinema ticket that cost £3.65 and a drink that cost £2.75

How much pocket money does he have left?

© Corbettmaths 2017