Name: _____ Primary 5-a-day Silver

18th April

$603 - 157$

$115 \div 5$

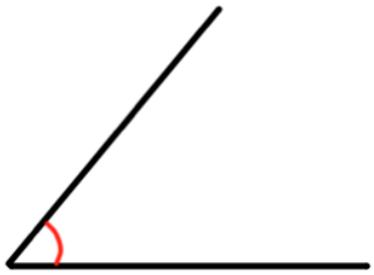

Here is an angle.

Circle what type of angle it is.

Reflex Obtuse

Right Acute

Write in the missing numbers

$$\begin{array}{r} 3\,\square\,9 \\ +\ \square\,3\,\square \\ \hline 5\,7\,2 \end{array}$$

Hannah has £900.

She spends $\frac{1}{3}$ on books and $\frac{2}{5}$ on presents

How much money does Hannah have left?

© Corbettmaths 2017