Name: _____ Primary 5-a-day Silver

19th August

$835 - 180$

45×7

Shade $\frac{7}{10}$ of this grid

Each card on the left matches one on the right.

Draw lines to match the cards which are **equal** in value

8 x 8	6 x 7
9 x 5	16 x 4
21 x 2	15 x 3
52 x 1	13 x 4

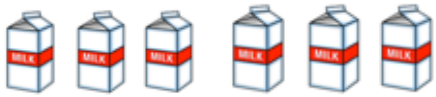

A carton of milk costs 64p

Find the cost of six cartons of milk

© Corbettmaths 2017