Name: _____ Primary 5-a-day Silver

8th March

$$\frac{2}{7} + \frac{2}{7} + \frac{2}{7}$$

$$135 \times 5$$

Orla has a rectangular tile with this design on it

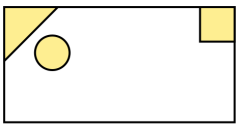

Circle the tiles that have the same design as Orla's tile

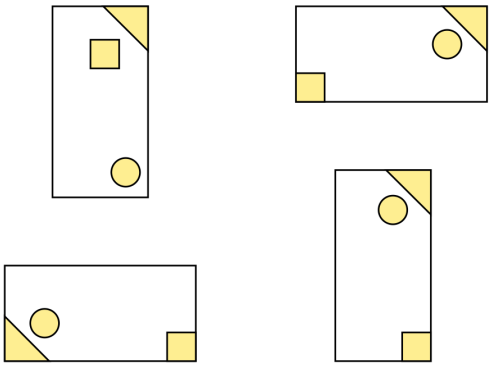

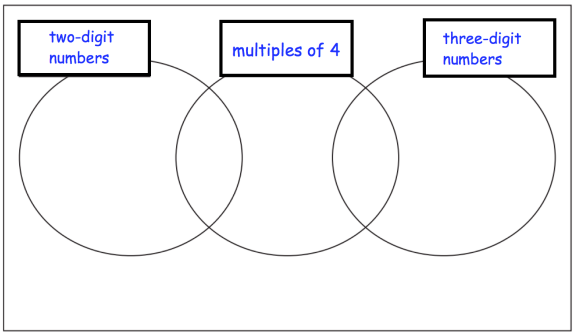

Write each number in its correct place on the diagram

9 20 45 200

© Corbettmaths 2017