Name: _____ Primary 5-a-day Bronze

8th December

5×9

$$\begin{array}{r} 25 \\ 25 \\ +\ 25 \\ \hline \end{array}$$

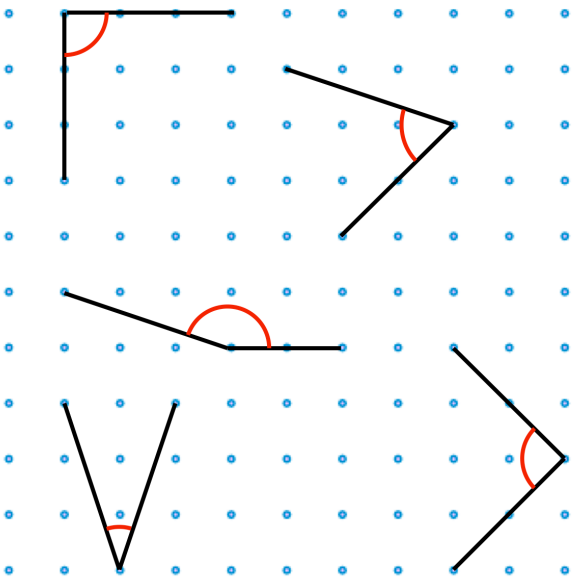

Tick the two right angles

Circle the obtuse angle

Eight children share a bag of grapes.

Each child gets **10** grapes.

There are **3** grapes left over.

How many grapes were in the bag altogether?

© Corbettmaths 2017