Name: _____ Primary 5-a-day Gold

24th December

$$0.75 = \frac{\square}{\square}$$

$$20\overline{)7360}$$

For each pattern for a tick if it has a line of symmetry or a cross if it does not.

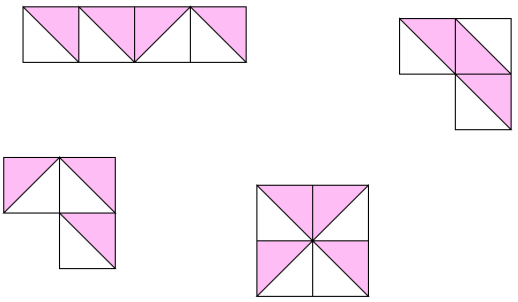

Draw a square on the grid with an area three times greater than the area of the triangle

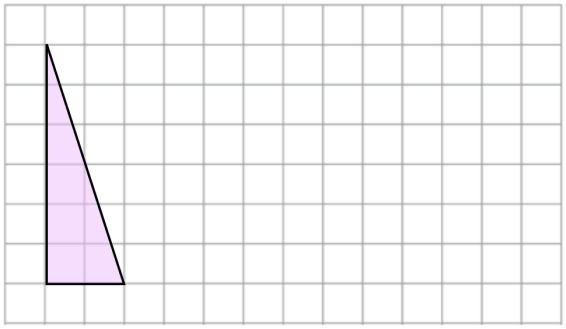

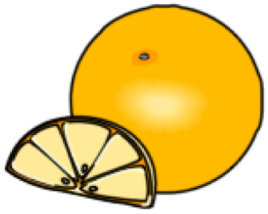

Joshua has £4 to spend on oranges.
Small oranges cost 25p each
Large oranges cost 35p each

He decides to buy only small oranges or only large oranges.

How many **more** small oranges than large oranges can he buy for £4?

© Corbettmaths 2017