Name: _____ Primary 5-a-day Gold

28th December

$$-15 + 31$$

$$7\frac{2}{3} = \frac{\square}{3}$$

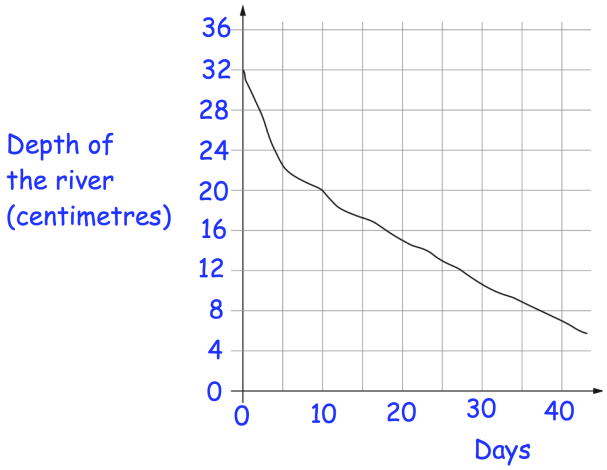

This graph shows the depth of a river during the summer

What is the depth of the river after 25 days?

After how many days was the depth 9cm?

Work out the mean of

42 86 100 1,000

© Corbettmaths 2017