Name: _____ Primary 5-a-day Gold

25th September

$9 \overline{)4\ 4\ 4\ 6}$

$508 \times 9 = 392 + \square$

Circle the prime numbers

17 27 37 47 57

Jessica buys a book and a pen for £5.50

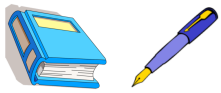

Jaymin buys the same book and 3 pens for £9.50

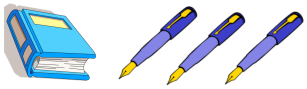

Calculate the cost of a book

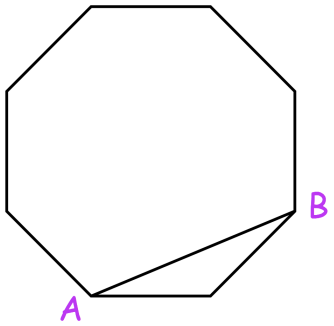

Here is a regular octagon with two vertices joined to make the line AB.

Join two vertices to draw a line **perpendicular** to AB

© Corbettmaths 2017