3rd September

1531×59

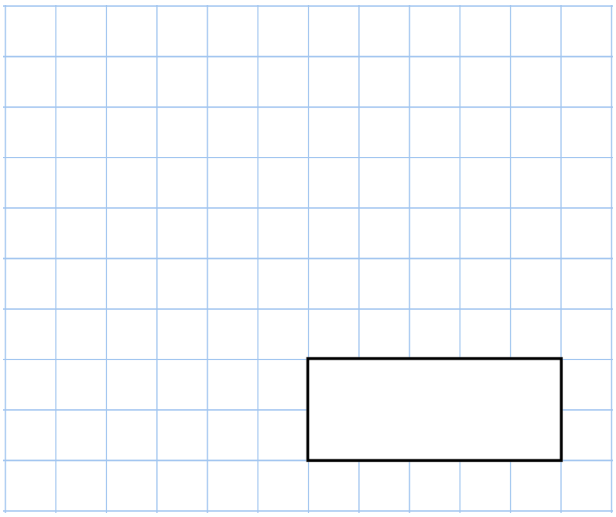

45% of 670

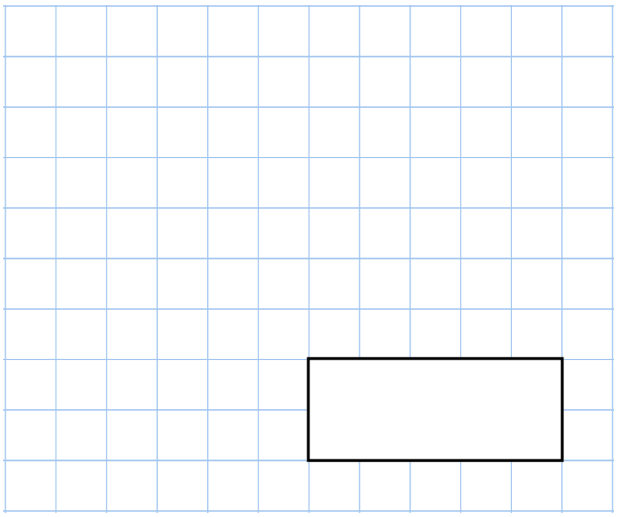

Draw a $200°$ angle

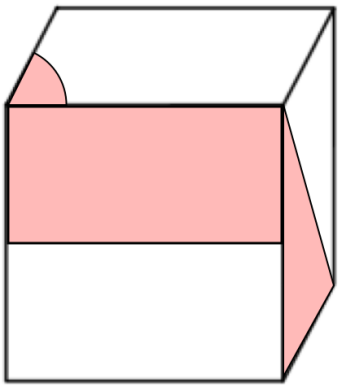

This cube has shapes drawn on three of its faces

The cube is turned to look like this.

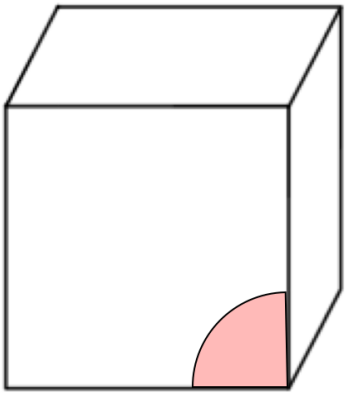

Draw and shade the missing shapes

© Corbettmaths 2017