Name: _____ Primary 5-a-day Silver

25th December

$717 - 150$

6×34

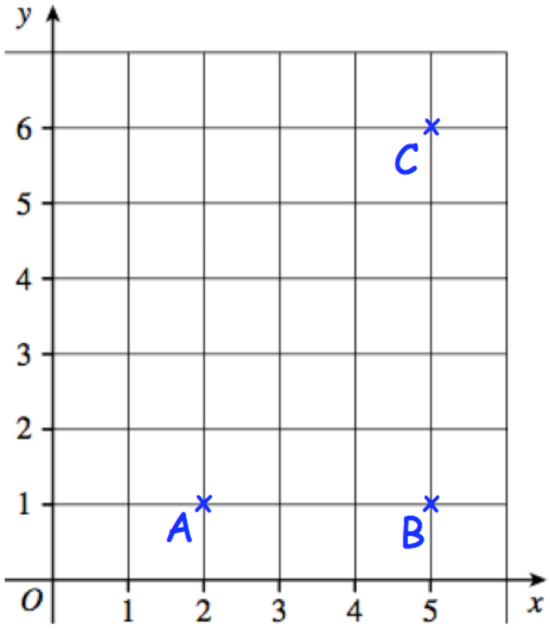

Write down the coordinates of the point B

ABCD is a rectangle.

Plot the point D on the grid

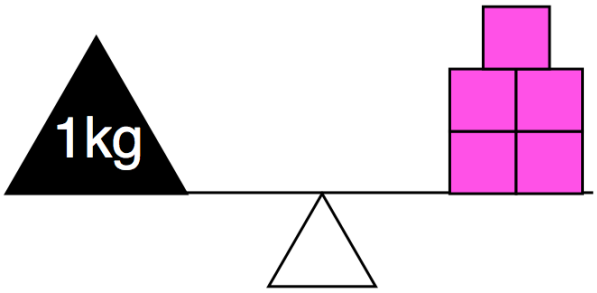

5 identical pink blocks have a mass of 1kg

Find the mass one pink block

© Corbettmaths 2017