Name: Answers

Primary 5-a-day

Bronze

11th May

3×9

27

$32 + 49$

81

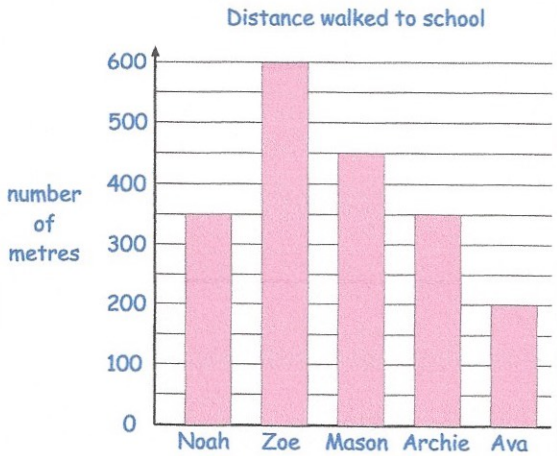

Who walks 600 metres to school?

Zoe

How far does Mason walk to school?

450m

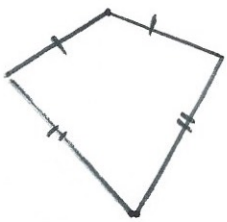

Draw a kite

© Corbettmaths 2017