Name: _____ Primary 5-a-day Silver

19th November

$144 \div 12$

$450 + 450 + 450$

The point A has the coordinates (3, 2)

Plot the point A on the grid

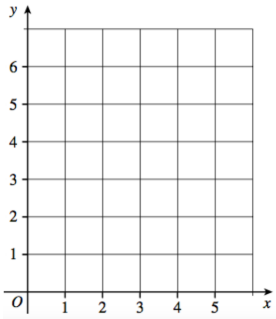

Total of 92

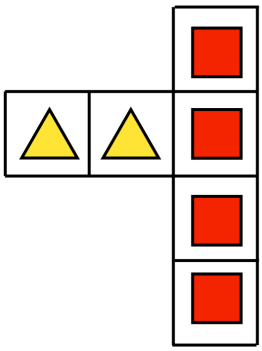

Total of 27

Each shape stands for a number.

Work out the value of each shape

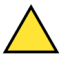 = _____

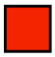 = _____

© Corbettmaths 2017