Name: _____ Primary 5-a-day Silver

7th November

$4{,}465 + 3{,}000$

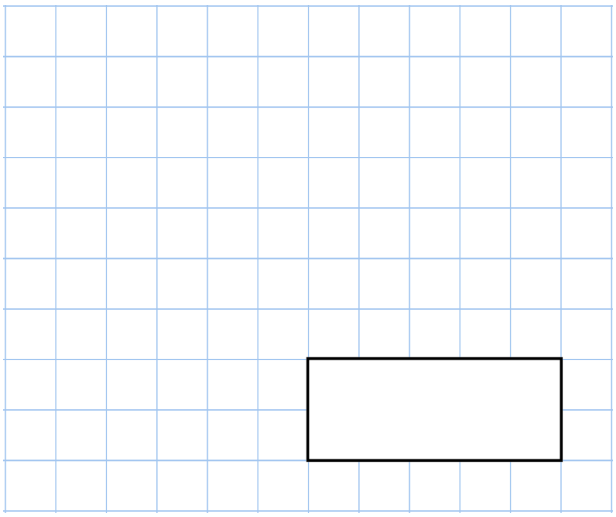

$10 \times 1{,}000$

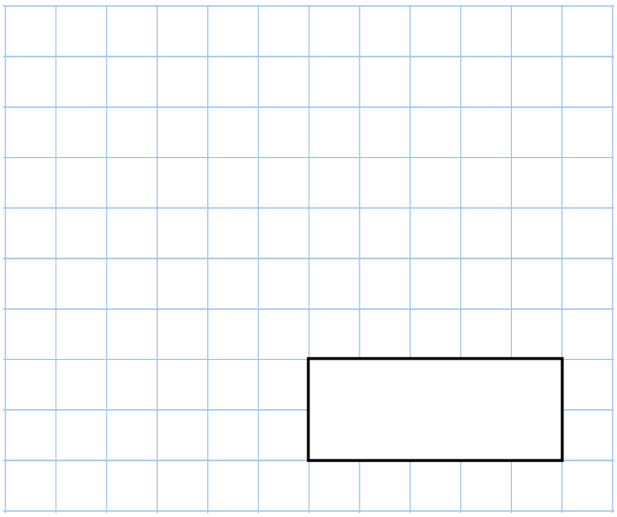

What type of triangle is shown on the grid?

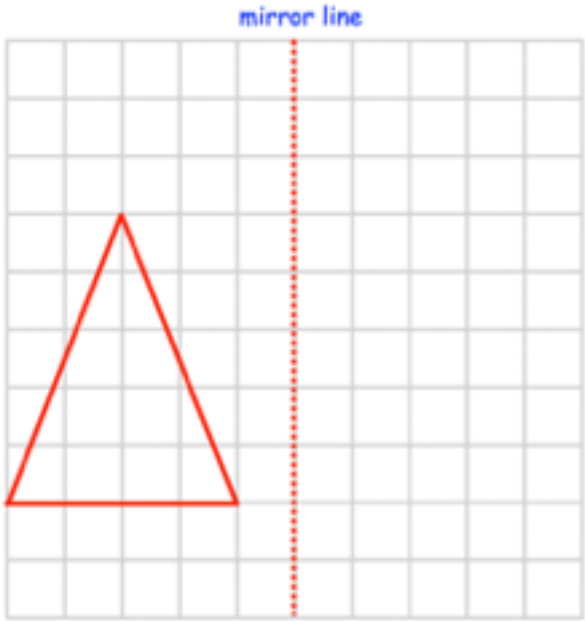

Reflect the triangle in the mirror line

Here is a number written in Roman numerals

XX

Write the number in figures

© Corbettmaths 2017