Name: _____ Primary 5-a-day Silver

4th October

$0.6 + 0.7 + 0.8 + 0.9$

$17 \times 4 = 200 - \square$

The numbers in this sequence increase by the same amount each time.

Write the missing number.

0.7 1.3 1.9 $\square$

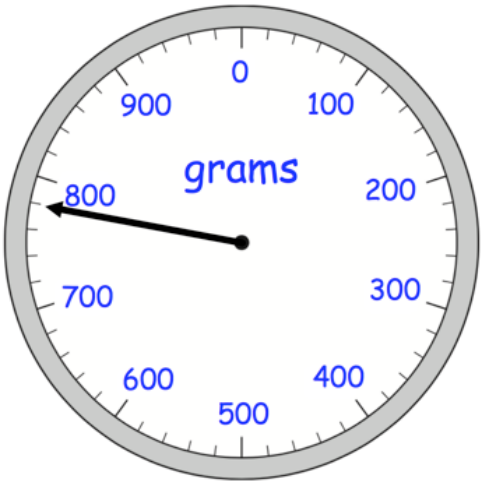

Frank places some oranges on a scale.

He takes away one orange.

The mass goes down by 130 grams.

Draw the pointer in its new position.

© Corbettmaths 2017