Name: _____ Primary 5-a-day Silver

5th October

$$305 + 826 + 185$$

$$\begin{array}{r} 173 \\ \times \quad 5 \\ \hline \end{array}$$

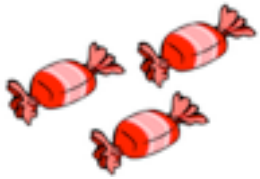

A teacher has 135 sweets.

She shares the sweets equally between 5 children.

How many sweets does each child receive?

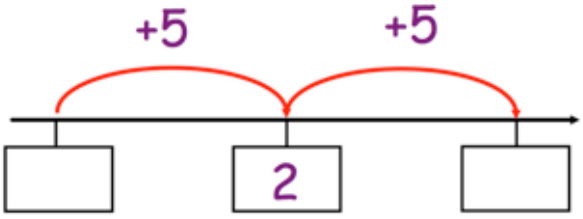

Here is part of a number line.

Write the missing numbers in the boxes.

Write the three missing numbers

$$\begin{array}{r} 4\ \square\ 7 \\ +\ \square\ 5\ \square \\ \hline 6\ 8\ 2 \end{array}$$

© Corbettmaths 2017