Name: _____ Primary 5-a-day Silver

**9th October**

$9 \times 1{,}000$

$80 \times 20$

List the first five multiples of 12

Write these numbers in order, starting with the smallest.

5.25 5.2 5.19 5.08 5.1

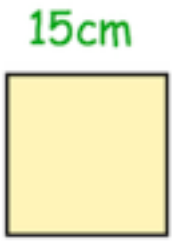

Work out the perimeter of this square

© Corbettmaths 2017