Name: _____ 5-a-day Bronze

16th June

$140 + 80$

$156 - 17$

Write a digit in each box to make the addition correct

8	☐	+	☐	=	9	5

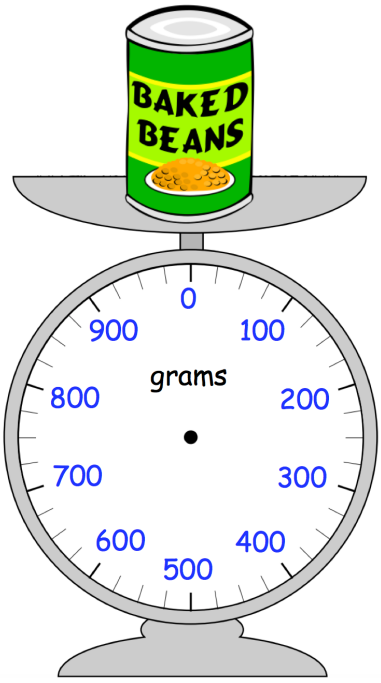

A can of beans has a mass of 350 grams

Draw an arrow on the scale to show 350g

Olivia has two cans of beans.

How much do two cans of beans weigh?

© Corbettmaths 2017