Name: _____ 5-a-day Bronze

7th March

$$40 + 25 = 100 - \square$$

$$44 \times 3$$

Find the two missing numbers

12 18 24 ▢ ▢

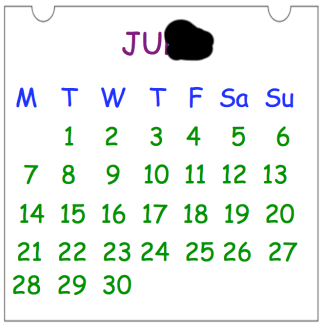

Lauren has spilt ink on her calendar.

Which month is shown, June or July?

What day is the 5th ?

What day is the 28th ?

© Corbettmaths 2017