Name: _____ 5-a-day Gold

21st July

$8 \div 100$

$5{,}067 \times 7$

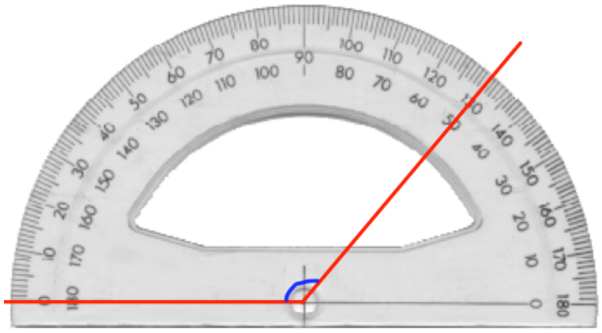

What size is the angle being measured?

A theatre as 75 rows.
There are 24 seats in each row.

During a show at the theatre, there are 180 empty seats

Work out how many people are watching the show

Here is a number written in Roman numerals

CXXIX

Write the number in figures

© Corbettmaths 2017