Name: _____ 5-a-day Platinum

21st May

55% of 840

$130 - 15 \times 5$

Michael runs one kilometre at a speed of 5 metres per second.

How long does it take Michael?

Give your answer in minutes and seconds.

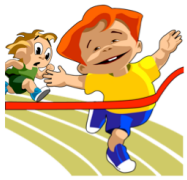

Work out the size of angle x

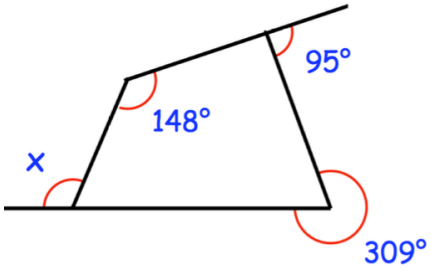

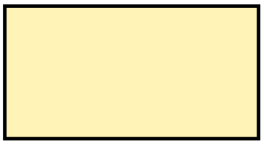

The length of this rectangle is twice its width.

The area of the rectangle is $162cm^2$

Work out the length of the rectangle

© Corbettmaths 2017