Name: _____ 5-a-day Silver

7th March

$7{,}660 + 155$

$5 \overline{)7\ 0\ 5}$

Put these temperatures in order, starting with the lowest

−14°C 9°C 15°C −8°C 3°C

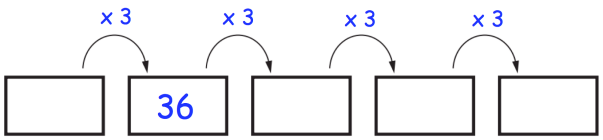

Fill in the missing numbers

A football team brings 8 coaches to a football match.

Each coach holds 53 fans.

How many fans in total are brought to the match by the 8 coaches?

© Corbettmaths 2017