Name: _____ Primary 5-a-day Bronze

19th April

$70 \div 5$

$70 + 40 + 110$

George puts these five numbers in their correct place on a number line.

209 197 211 195 208

Write the number **furthest** away from 200

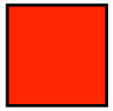

Name this shape

_____

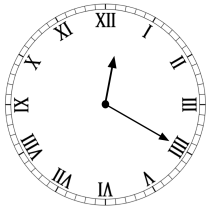

Draw a semi-circle

What time is shown on the clock?

_____ minutes past _____

© Corbettmaths 2017

Name: _____ Primary 5-a-day Bronze

19th April

$70 \div 5$

$70 + 40 + 110$

George puts these five numbers in their correct place on a number line.

209 197 211 195 208

Write the number **furthest** away from 200

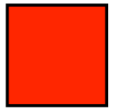

Name this shape

_____

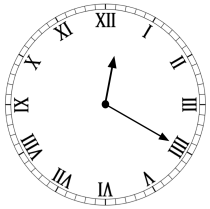

Draw a semi-circle

What time is shown on the clock?

_____ minutes past _____

© Corbettmaths 2017

www.corbettmaths.com