Name: _____ Primary 5-a-day Bronze

5th April

$\frac{1}{2}$ of 16

3×18

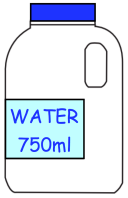

A bottle of water holds 750 millilitres

200 millilitres of water is poured out

How much water is left?

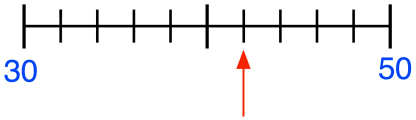

What number is the arrow pointing to?

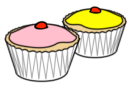

Gianluca, James and Henry run a charity cake sale.

They want to make 42 cupcakes in total

How many cupcakes should each boy make?

© Corbettmaths 2017

Name: _____ Primary 5-a-day Bronze

5th April

$\frac{1}{2}$ of 16

3×18

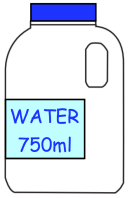

A bottle of water holds 750 millilitres

200 millilitres of water is poured out

How much water is left?

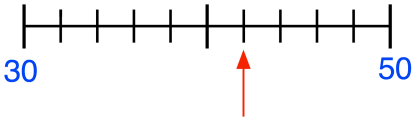

What number is the arrow pointing to?

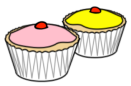

Gianluca, James and Henry run a charity cake sale.

They want to make 42 cupcakes in total

How many cupcakes should each boy make?

© Corbettmaths 2017 www.corbettmaths.com