Name: _____ Primary 5-a-day Bronze

16th August

$11 + 12 + 13$

$100 \div 5$

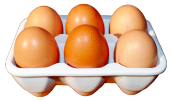

There are 6 eggs in a carton.

Anna buys 9 cartons of egg.

How many eggs does Anna buy?

The temperature in Belfast is 7℃

The temperature in Cairo is 25℃

What is the difference between the two temperatures?

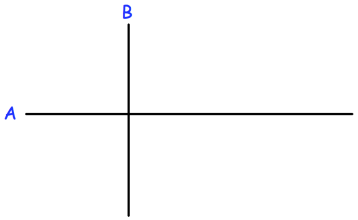

Circle the correct word to complete the sentence below.

Line A and Line B are _____

parallel **perpendicular** **equal**

Name: _____ Primary 5-a-day Bronze

16th August

$11 + 12 + 13$

$100 \div 5$

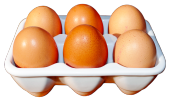

There are 6 eggs in a carton.

Anna buys 9 cartons of egg.

How many eggs does Anna buy?

The temperature in Belfast is 7℃

The temperature in Cairo is 25℃

What is the difference between the two temperatures?

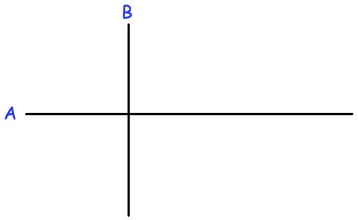

Circle the correct word to complete the sentence below.

Line A and Line B are _____

parallel **perpendicular** **equal**