Name: _____ Primary 5-a-day Bronze

21st July

9×4

$62 \div 2$

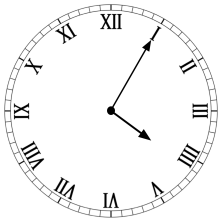

What time is shown on the clock?

minutes past

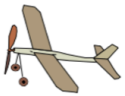

A toy costs £6

A shop makes £48 from selling the toy

How many toys were sold?

Find the missing number

5 → + 4 → × 3 → ○

© Corbettmaths 2017

Name: _____ Primary 5-a-day Bronze

21st July

9×4

$62 \div 2$

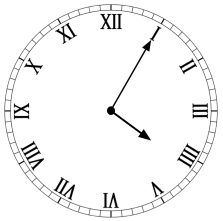

What time is shown on the clock?

minutes past

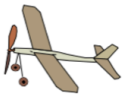

A toy costs £6

A shop makes £48 from selling the toy

How many toys were sold?

Find the missing number

5 → + 4 → × 3 → ○

© Corbettmaths 2017

www.corbettmaths.com