Name: _____ Primary 5-a-day Bronze

26th July

$33 + 49 + 17$

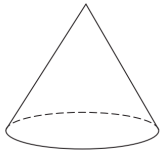

Write down the name of this 3D shape

_____

8 7 9

Using each number card once, make the **largest** possible number

Bethany puts five 20p pieces into the piggy bank.

Her mum then puts five 50p pieces into the piggy bank.

How much money is in the piggy bank?

$423 - 15$

Write down the name of this 3D shape

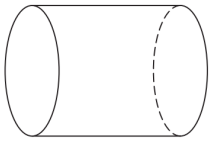

_____

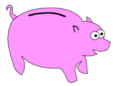

© Corbettmaths 2017

Name: _____ Primary 5-a-day Bronze

26th July

$33 + 49 + 17$

Write down the name of this 3D shape

_____

8 7 9

Using each number card once, make the **largest** possible number

Bethany puts five 20p pieces into the piggy bank.

Her mum then puts five 50p pieces into the piggy bank.

How much money is in the piggy bank?

$423 - 15$

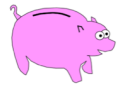

Write down the name of this 3D shape

_____

© Corbettmaths 2017