Name: _____ Primary 5-a-day Bronze

31st July

$6 \times 2 \times 5$

$2 \overline{)34}$

A music lesson begins at 2:30pm

The music lesson ends at 3:05pm

How long did the lesson last?

Menu

Burger	90p
Egg	70p
Chips	80p
Mash	65p
Drink	55p

Emma buys a portion of chips and a burger.

How much does she pay?

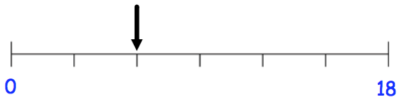

What number is the arrow pointing to?

Name: _____ Primary 5-a-day Bronze

31st July

$6 \times 2 \times 5$

$2 \overline{)34}$

A music lesson begins at 2:30pm

The music lesson ends at 3:05pm

How long did the lesson last?

Menu

Burger	90p
Egg	70p
Chips	80p
Mash	65p
Drink	55p

Emma buys a portion of chips and a burger.

How much does she pay?

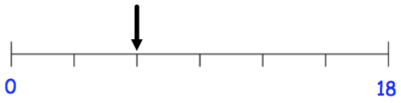

What number is the arrow pointing to?