Name: _____ Primary 5-a-day Bronze

8th October

$4 + 24 = 2 \times \square$	40×5
Find the number halfway between 6 and 12	6 $\square$ 12
A rectangle has exactly 3 right angles True / False	A triangle cannot have 2 right angles True / False
Draw a horizontal line	Draw a vertical line

Name: _____ Primary 5-a-day Bronze

8th October

$4 + 24 = 2 \times \square$	40×5
Find the number halfway between 6 and 12	6 $\square$ 12
A rectangle has exactly 3 right angles True / False	A triangle cannot have 2 right angles True / False
Draw a horizontal line	Draw a vertical line

© Corbettmaths 2017 www.corbettmaths.com