Name: _____ Primary 5-a-day Gold

2nd April

Simplify $\frac{12}{16}$

720×9

James earns £12 per hour.
He works 19 hours in one week.
He gives 10% of his earning to his sister.

How much does he give to his sister?

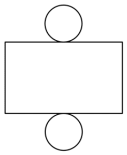

This is the net for a 3D shape.

Sketch the 3D shape.

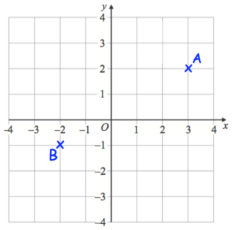

Write down the coordinates of A.

Write down the coordinates of B

Name: _____ Primary 5-a-day Gold

2nd April

Simplify $\frac{12}{16}$

720×9

James earns £12 per hour.
He works 19 hours in one week.
He gives 10% of his earning to his sister.

How much does he give to his sister?

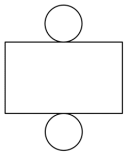

This is the net for a 3D shape.

Sketch the 3D shape.

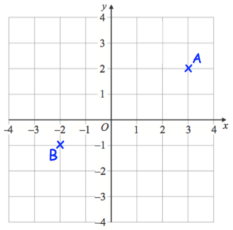

Write down the coordinates of A.

Write down the coordinates of B

© Corbettmaths 2017 www.corbettmaths.com