Name: _____ Primary 5-a-day Gold

25th April

$\square^3 = 8$

$\frac{1}{15} + \frac{4}{5}$

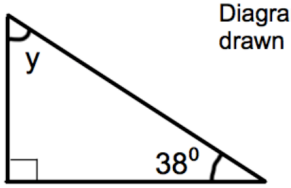

Diagram not drawn accurately

Find the size of angle y

Arrange in order, from smallest to largest

$\frac{1}{4}$ 0.19 0.3 26% $\frac{1}{5}$

The cost of hiring a school hall is found by

£25 x number of hours

Dylan hired the school hall and the total cost was £275

How long did he hire the school hall for?

© Corbettmaths 2017

Name: _____ Primary 5-a-day Gold

25th April

$\square^3 = 8$

$\frac{1}{15} + \frac{4}{5}$

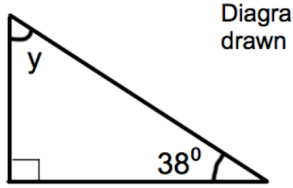

Diagram not drawn accurately

Find the size of angle y

Arrange in order, from smallest to largest

$\frac{1}{4}$ 0.19 0.3 26% $\frac{1}{5}$

The cost of hiring a school hall is found by

£25 x number of hours

Dylan hired the school hall and the total cost was £275

How long did he hire the school hall for?

© Corbettmaths 2017

www.corbettmaths.com