Name: _____ Primary 5-a-day Gold

17th August

$10\% \text{ of } 3{,}200$

$1{,}140 \div 20$

5 children take part in a race.
Their times are:

Jonah 19.23 seconds
Noah 19.4 seconds
Jeremy 19.09 seconds
David 19.155 seconds
Alan 19.38 seconds

The top three children win gold, silver and bronze medals.

Who won the silver medal?

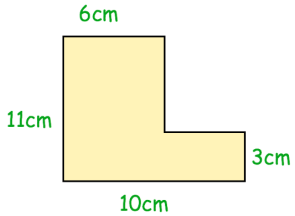

Find the area of this shape

How many seconds are there in an hour?

How many hours are there in March?

© Corbettmaths 2017

Name: _____ Primary 5-a-day Gold

17th August

$10\% \text{ of } 3{,}200$

$1{,}140 \div 20$

5 children take part in a race.
Their times are:

Jonah 19.23 seconds
Noah 19.4 seconds
Jeremy 19.09 seconds
David 19.155 seconds
Alan 19.38 seconds

The top three children win gold, silver and bronze medals.

Who won the silver medal?

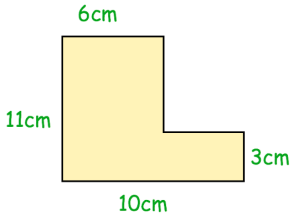

Find the area of this shape

How many seconds are there in an hour?

How many hours are there in March?

© Corbettmaths 2017

www.corbettmaths.com